How Many? 1, 2, 3

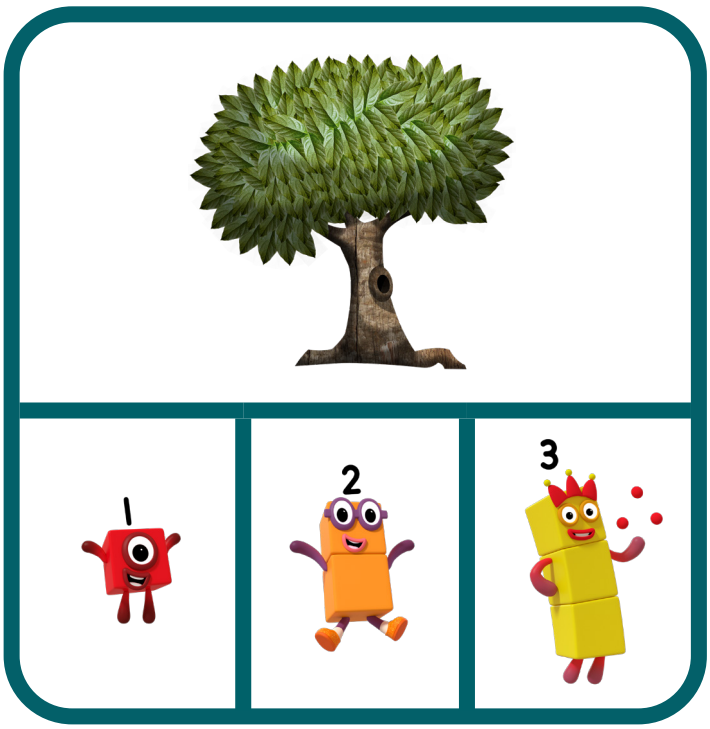

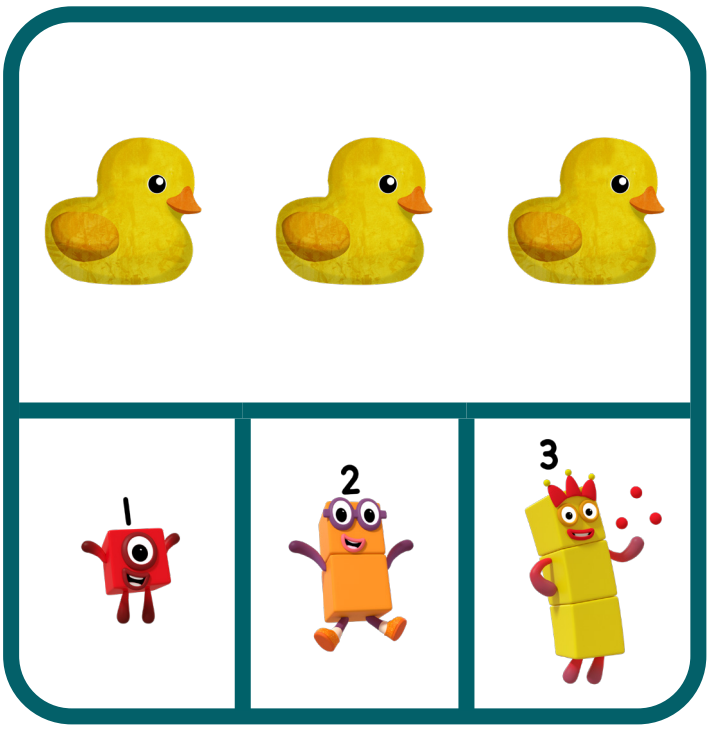

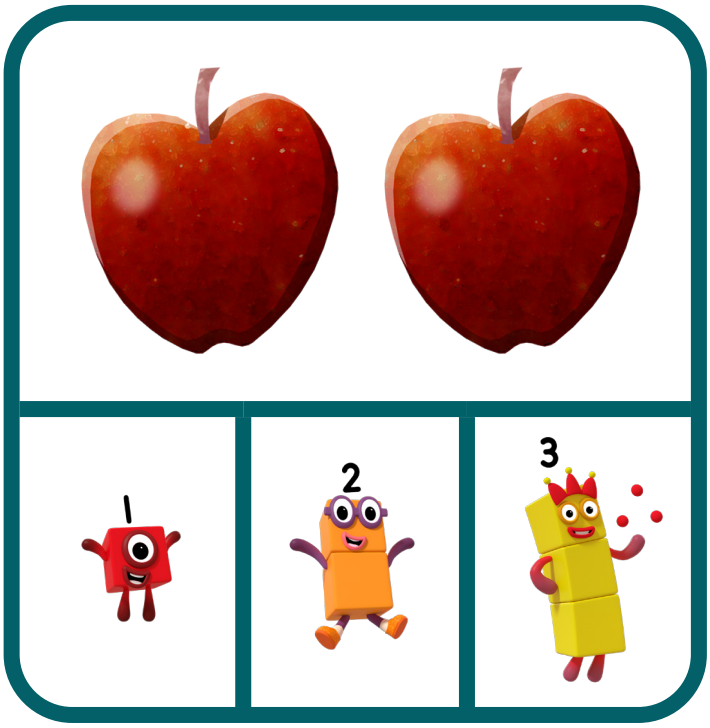

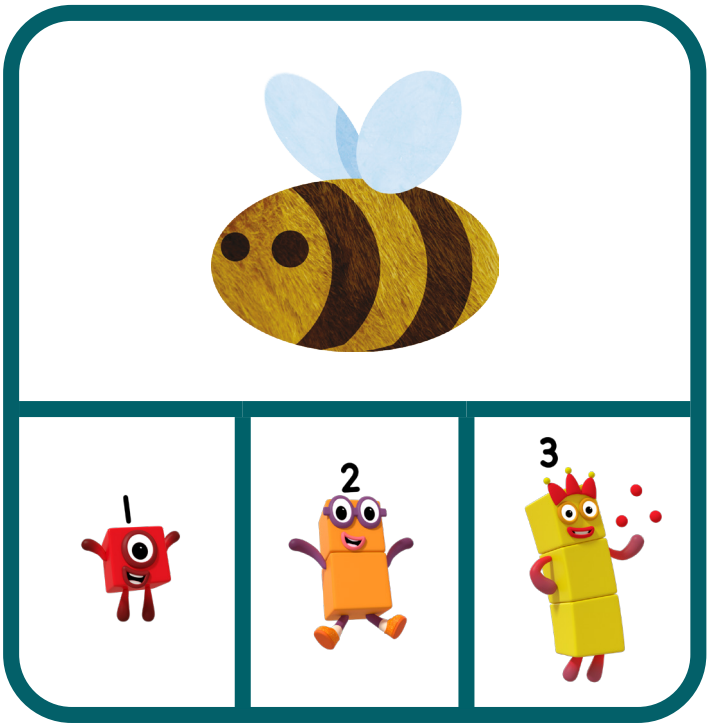

Count the number of objects in the picture. Circle the correct Numberblock to show how many objects there are.

© 2020 Alphablocks Ltd. All rights reserved.

Looking for more Numberblocks Fun?
Go to www.numberblocks.tv

How Many? 1, 2, 3

The Numberblocks have been counting how many objects there are. Are they right? Help them check.

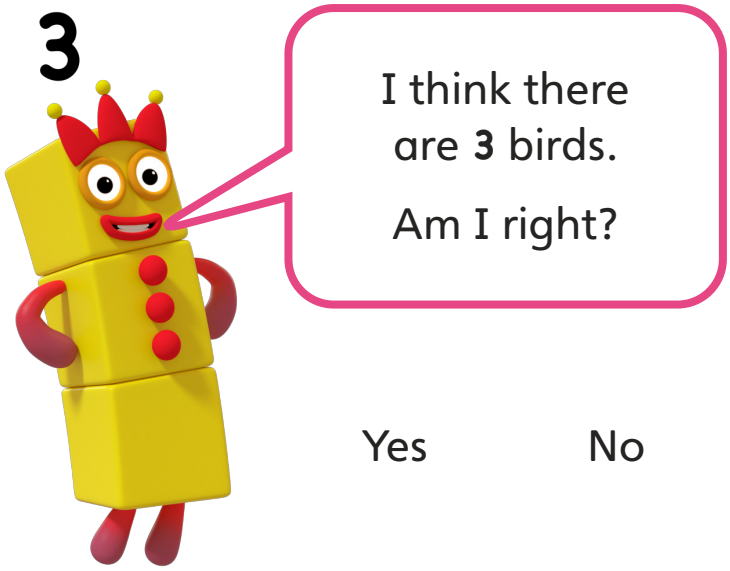

Yes No

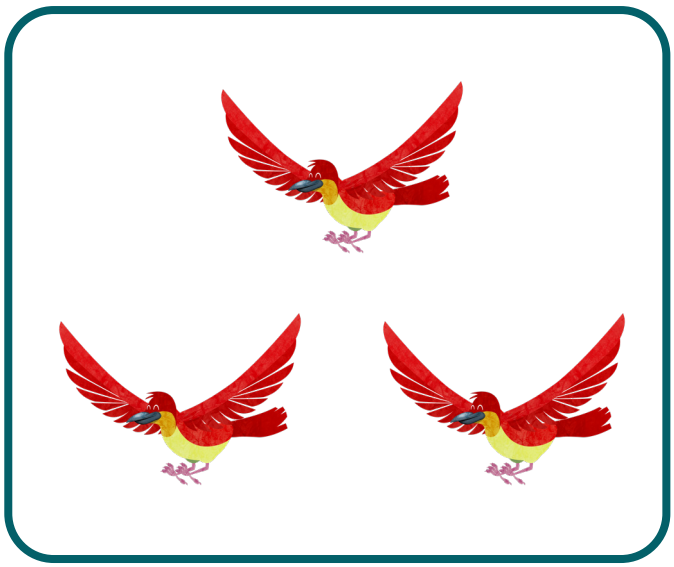

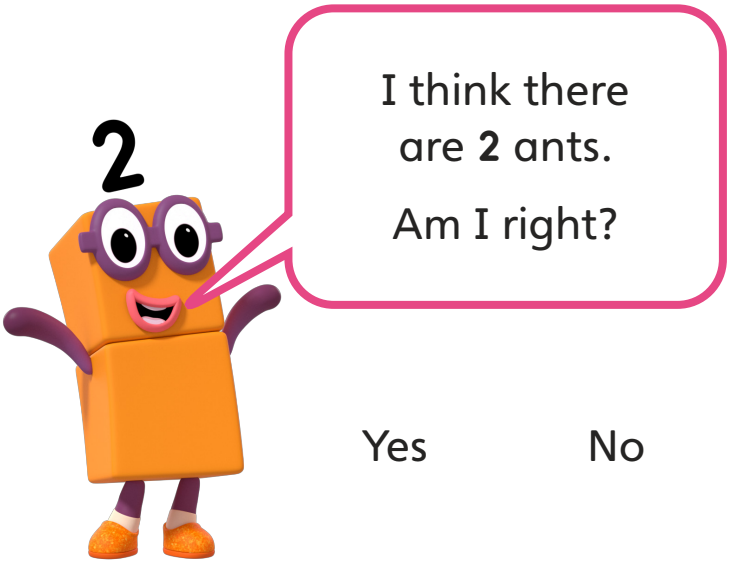

Yes No

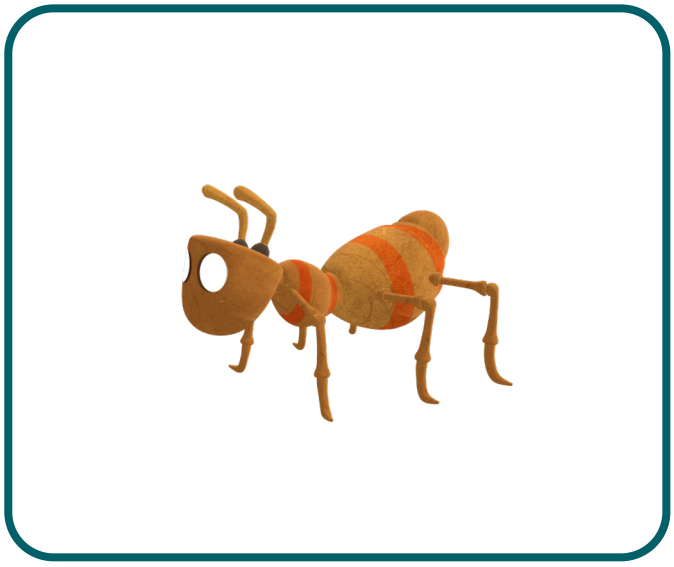

© 2020 Alphablocks Ltd. All rights reserved.

Looking for more Numberblocks Fun?
Go to www.numberblocks.tv